Bal Bharati
PUBLIC SCHOOL
Gangaram Hospital Marg, New Delhi-110060
(An Institution of the Child Education Society (Regd.))
Website : bbpsgr.balbharati.org ; e-mail : bbpsgrh@balbharati.org

PRIMARY DEPARTMENT

Session- 2024-25

Worksheet 2 **Subject: Critical Thinking** **Date: _____**

Name:_____ **Class IV /Sec:___** **Roll No._____**

Q1.

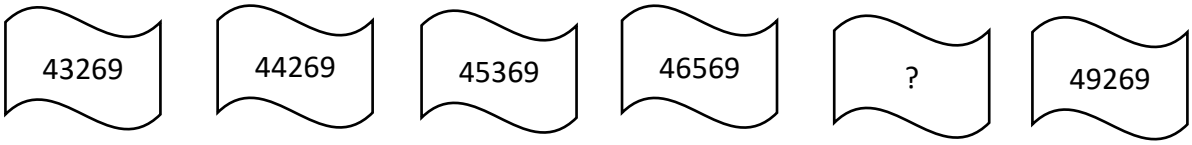

Find the missing number.

i) 48769 **ii) 47869** **iii) 48569** **iv) 48269**

Q2. Find the missing number if certain rule is followed either row-wise or column-wise.

i) 78 **ii) 87**

iii) 28 **iv) 39**

14	36	50
23	39	62
21	18	?

Q3. How many meaning ful words can be formed from the third , eighth, tenth and eighteenth letters of the given alphabet series?

Z M N Q S V B W X A B U M F R T N O

i) none **ii) one** **iii) two** **iv) more than two**

Q4.

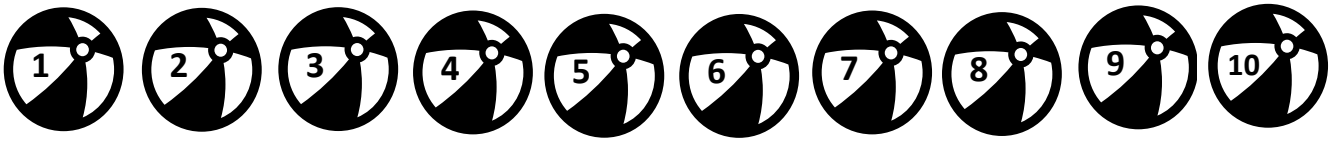

Ten balls are put in a row. Look at the figure and answer the questions based on it.

A) if two more balls are added on the left of ball 1, then how many balls will be right of ball 4?

i) 6 **ii) 5** **iii) 4** **iv) 7**

B) If two more balls are added between ball 5 and ball 6, then how many balls are there between ball 3 and ball 9?

i) 5 **ii) 6** **iii) 7** **iv) 9**

Q5. Sahil is taller than Meeta and shorter than Priyanka only. Meeta is not the shortest. Priyanka is taller than Kartik. Who is the shortest?

i) Kartik **ii) Meeta** **iii) Sahil** **iv) Priyanka**

Q6. How many possible combinations of 1 color and 1 item are possible from the given colours and items.

Item	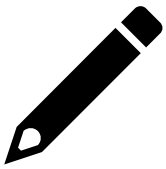	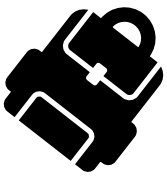		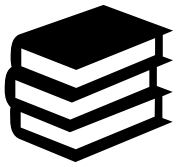	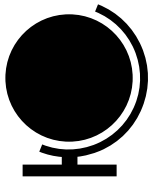	
Color	**Red**	**Blue**	**White**	**Pink**	**Green**	**Yellow**

i) 10 **ii) 18** **iii) 28** **iv) 24**

Q7. Which of the following figures is the mirror image of the given figure?

i) 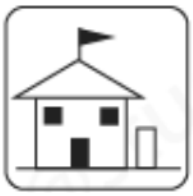

ii) 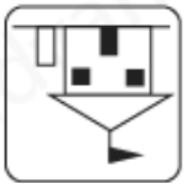

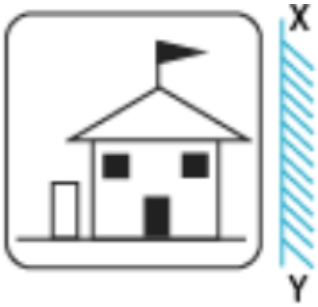

iii) 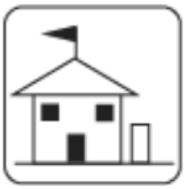

iv) 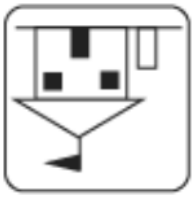

Q8. Which of the following options is exactly embedded or hidden in figure X

A) 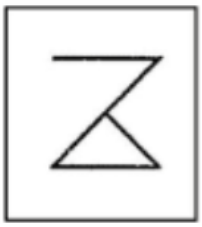

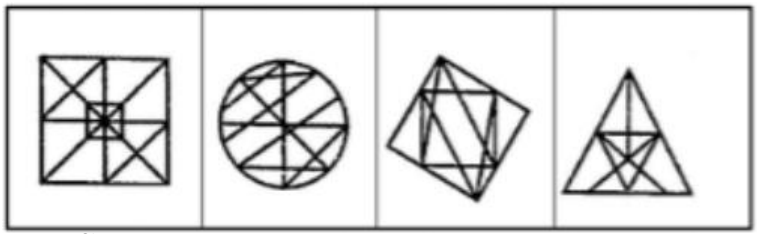

i) **ii)** **iii)** **iv)**

B) 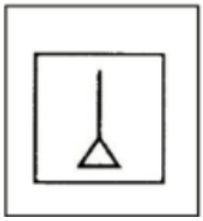

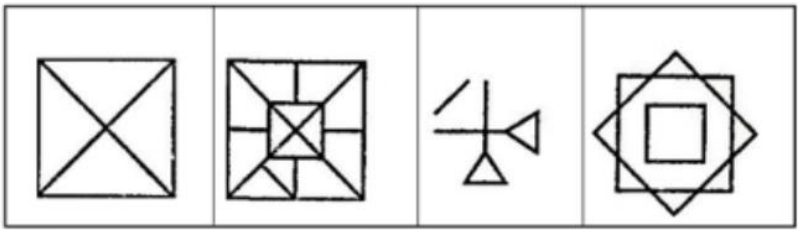

i) **ii)** **iii)** **iv)**